1

8+6=

2

9+8=

3

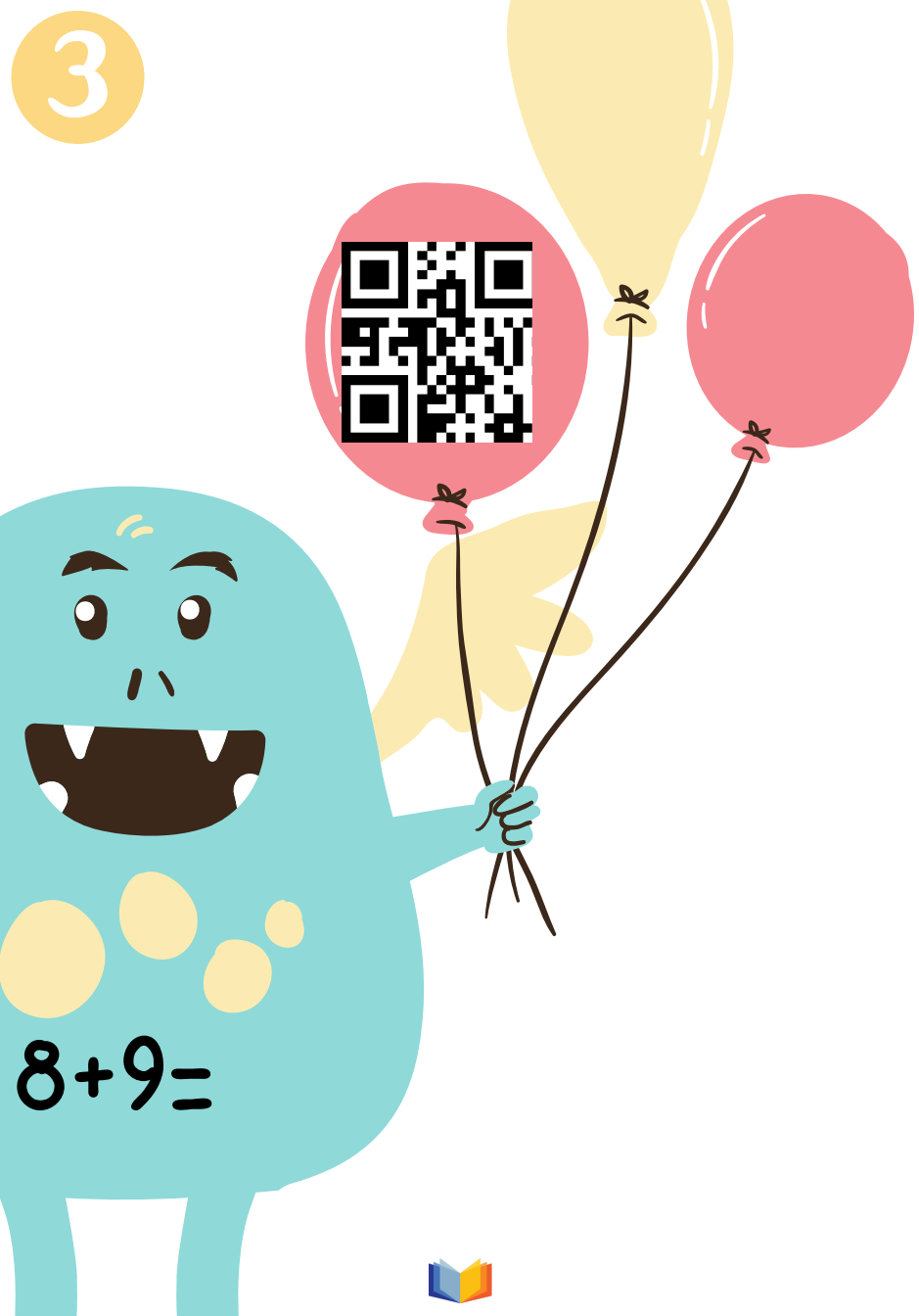

8+9=

4

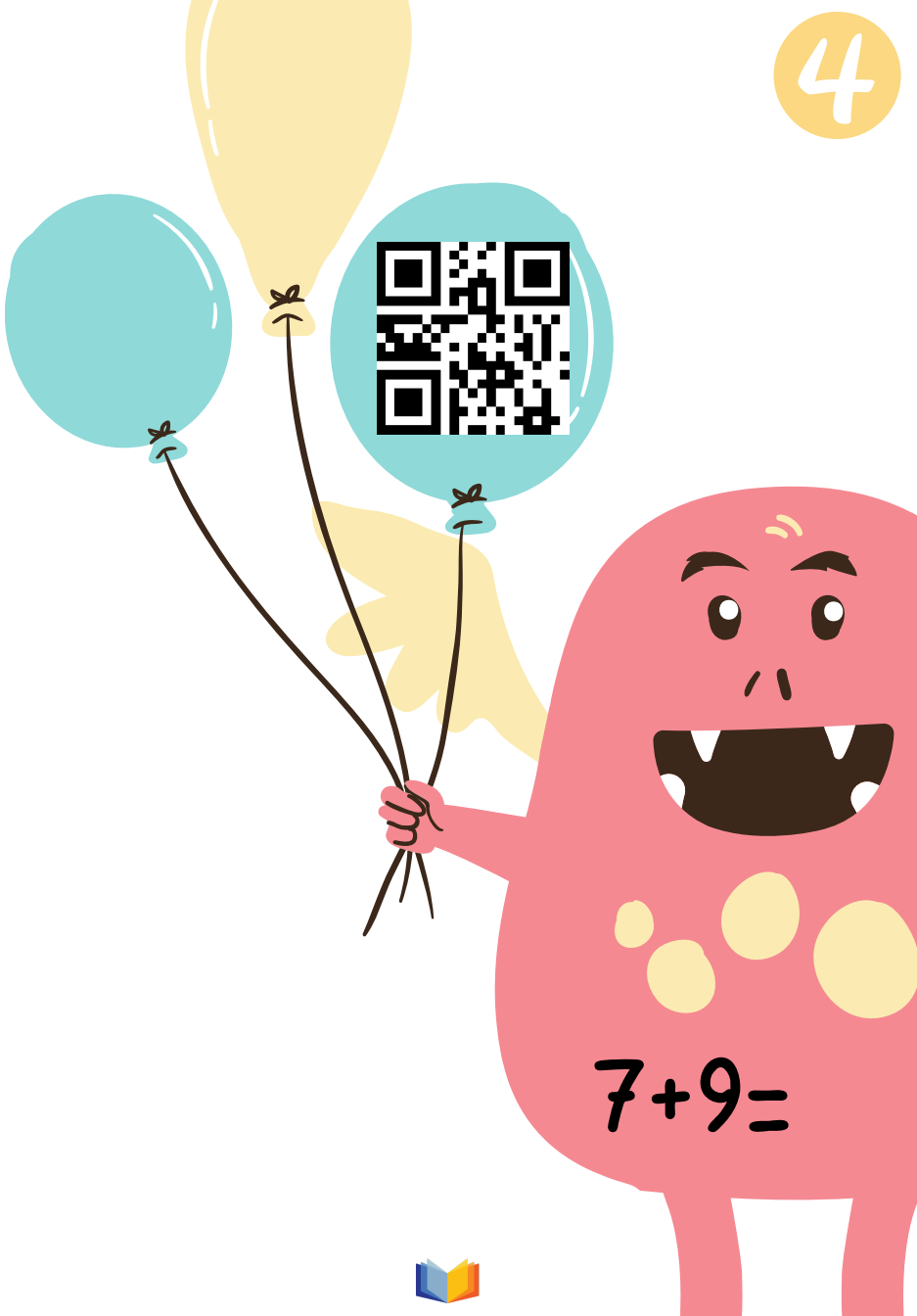

7+9=

5

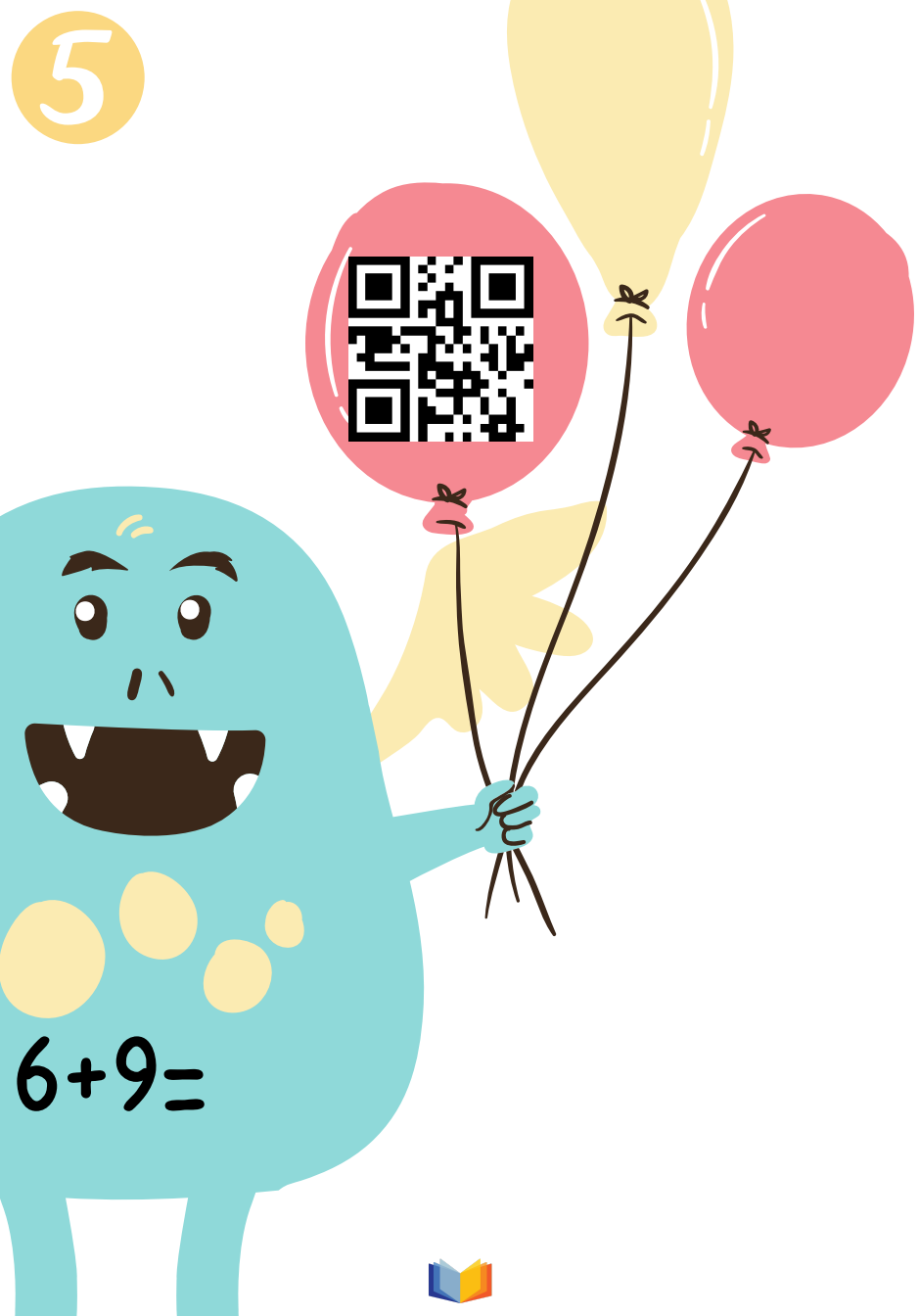

6

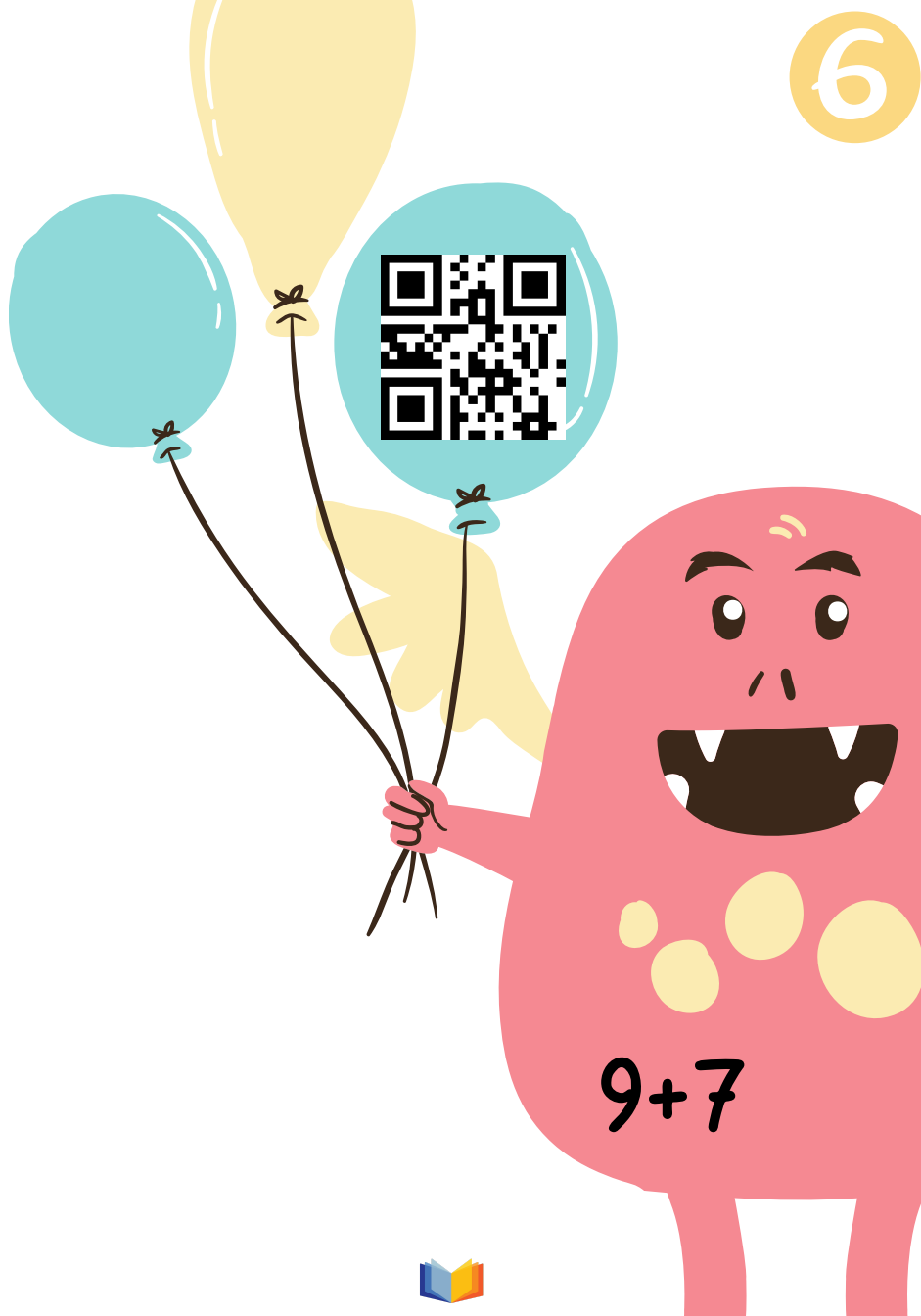

7

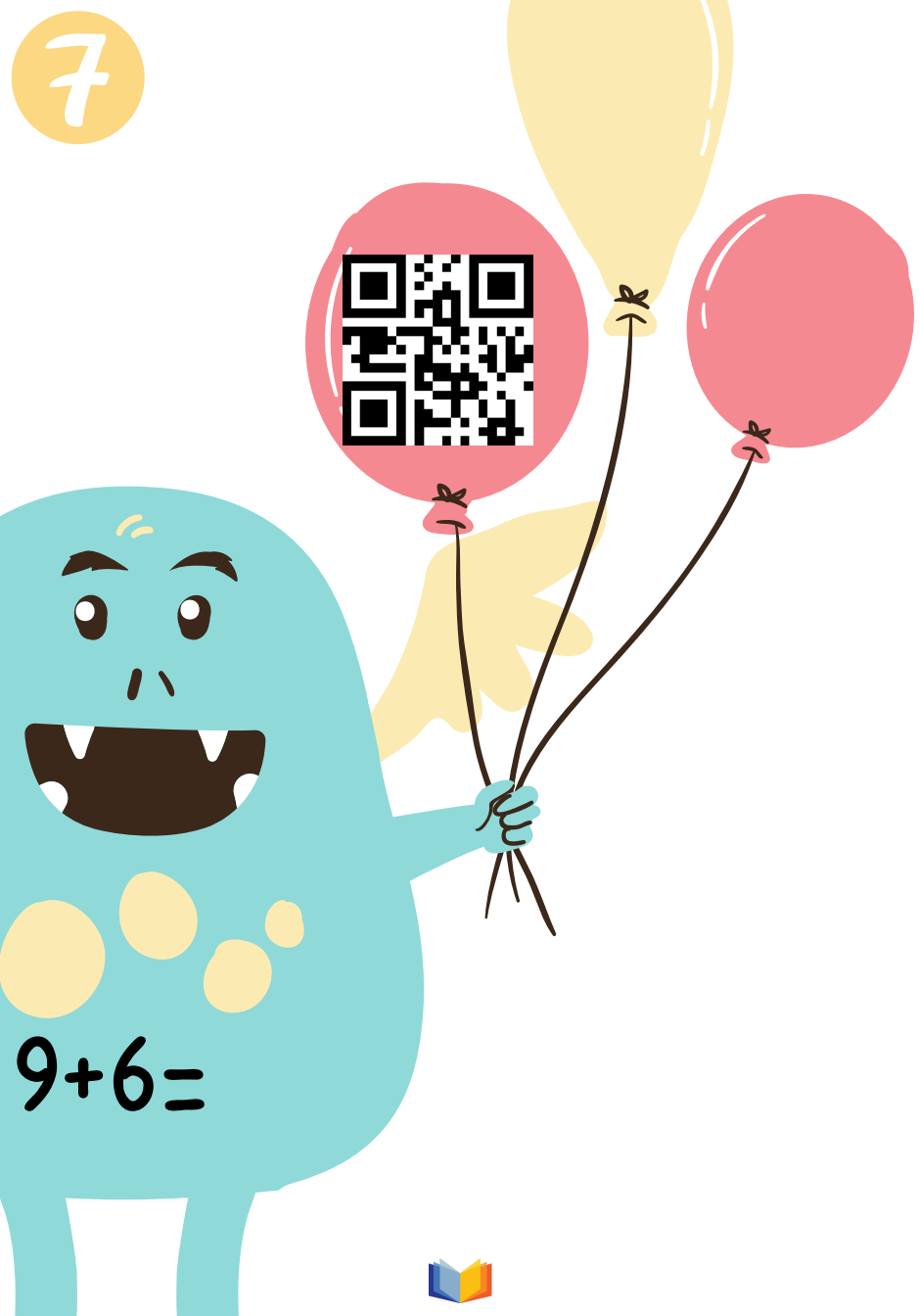

9+6=

8

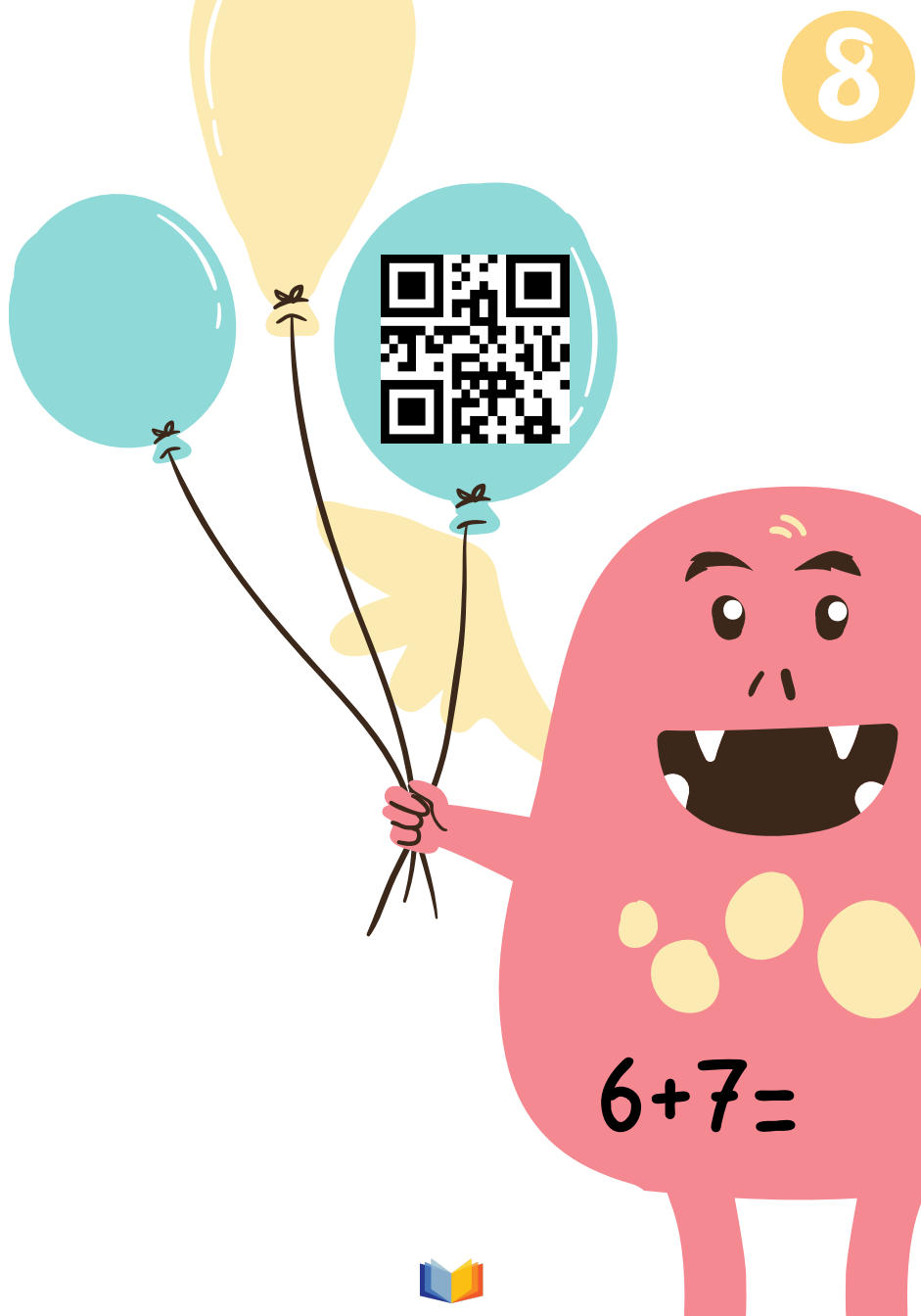

6+7=

9

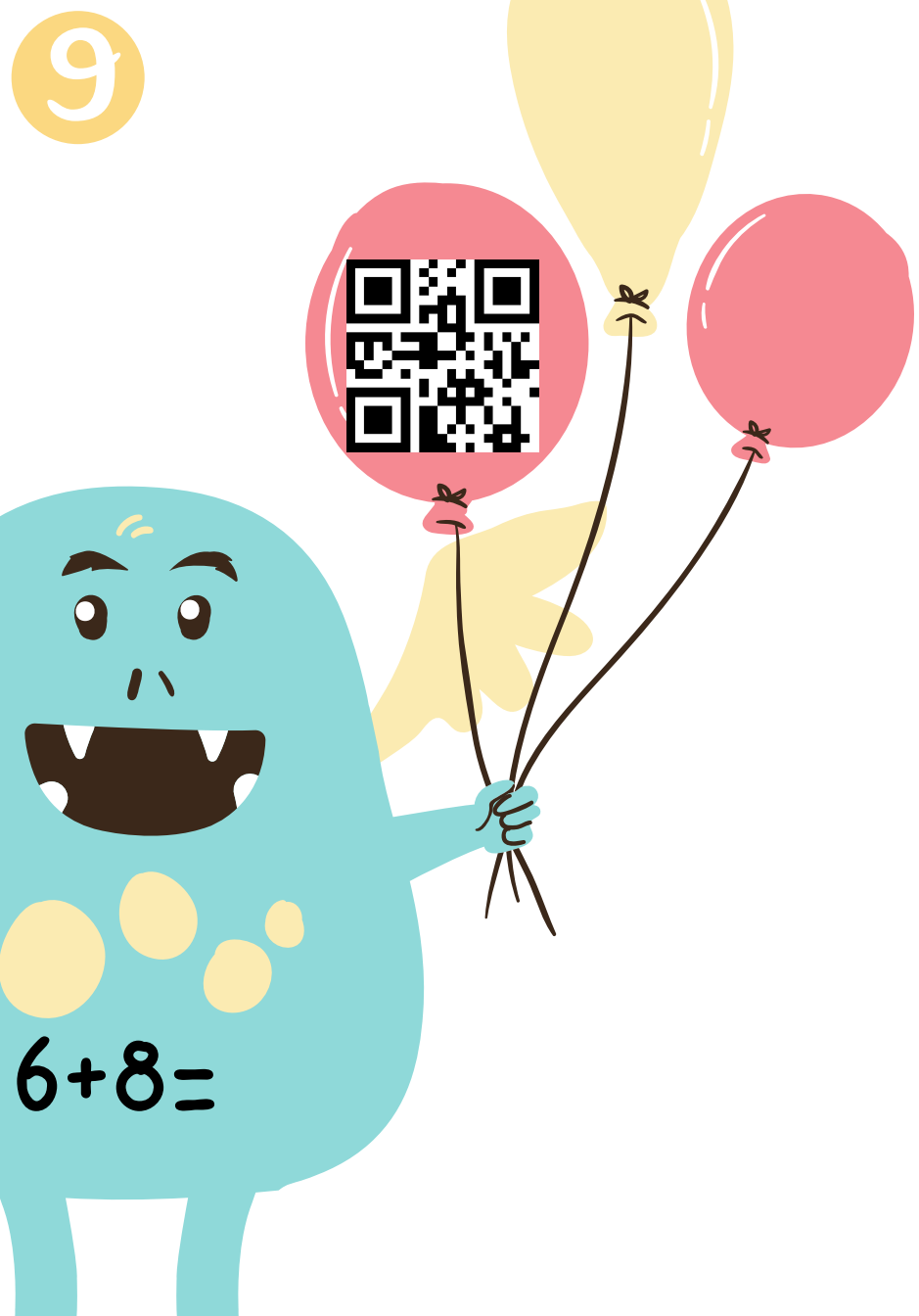

6+8=

10

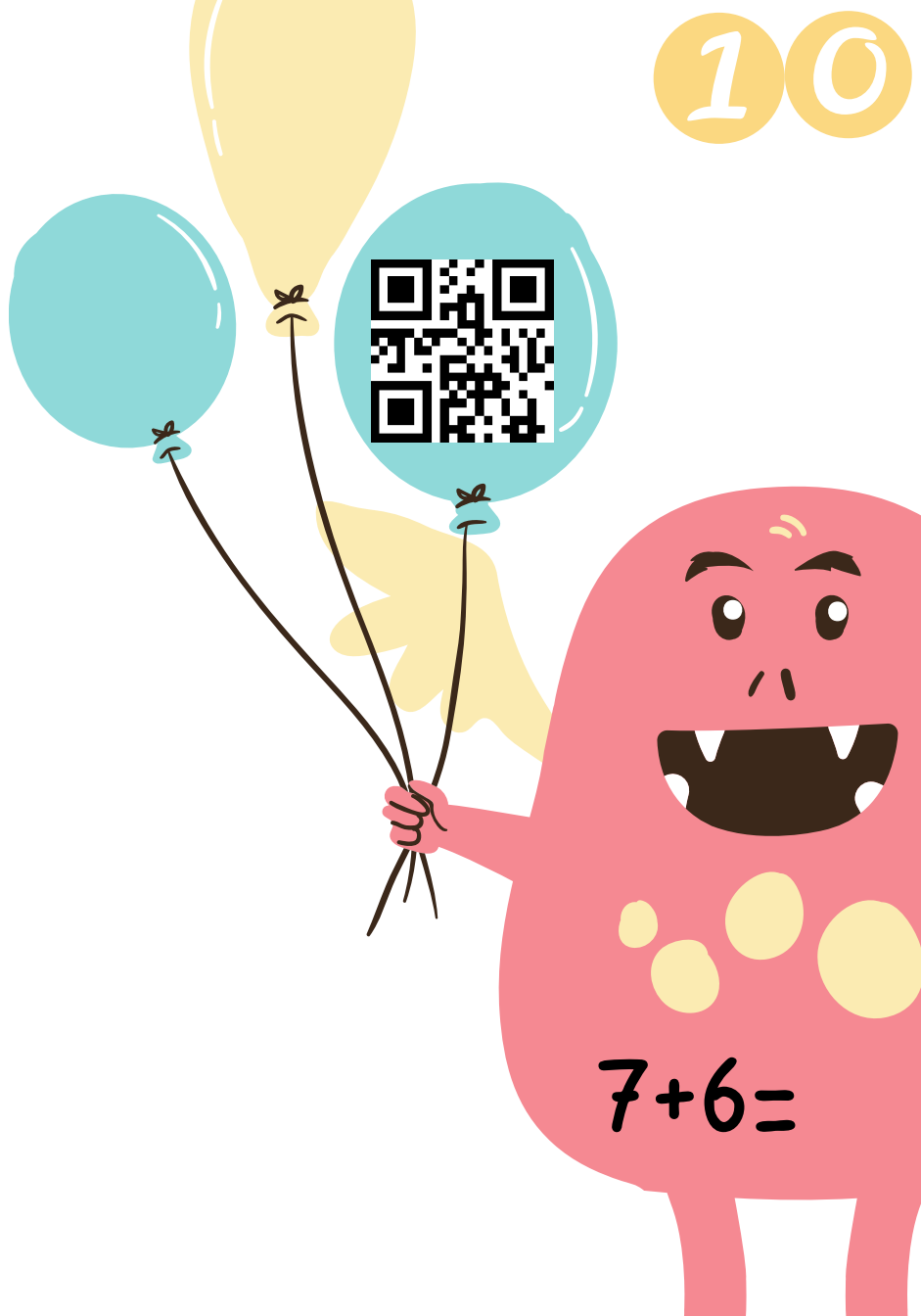

7+6=

11

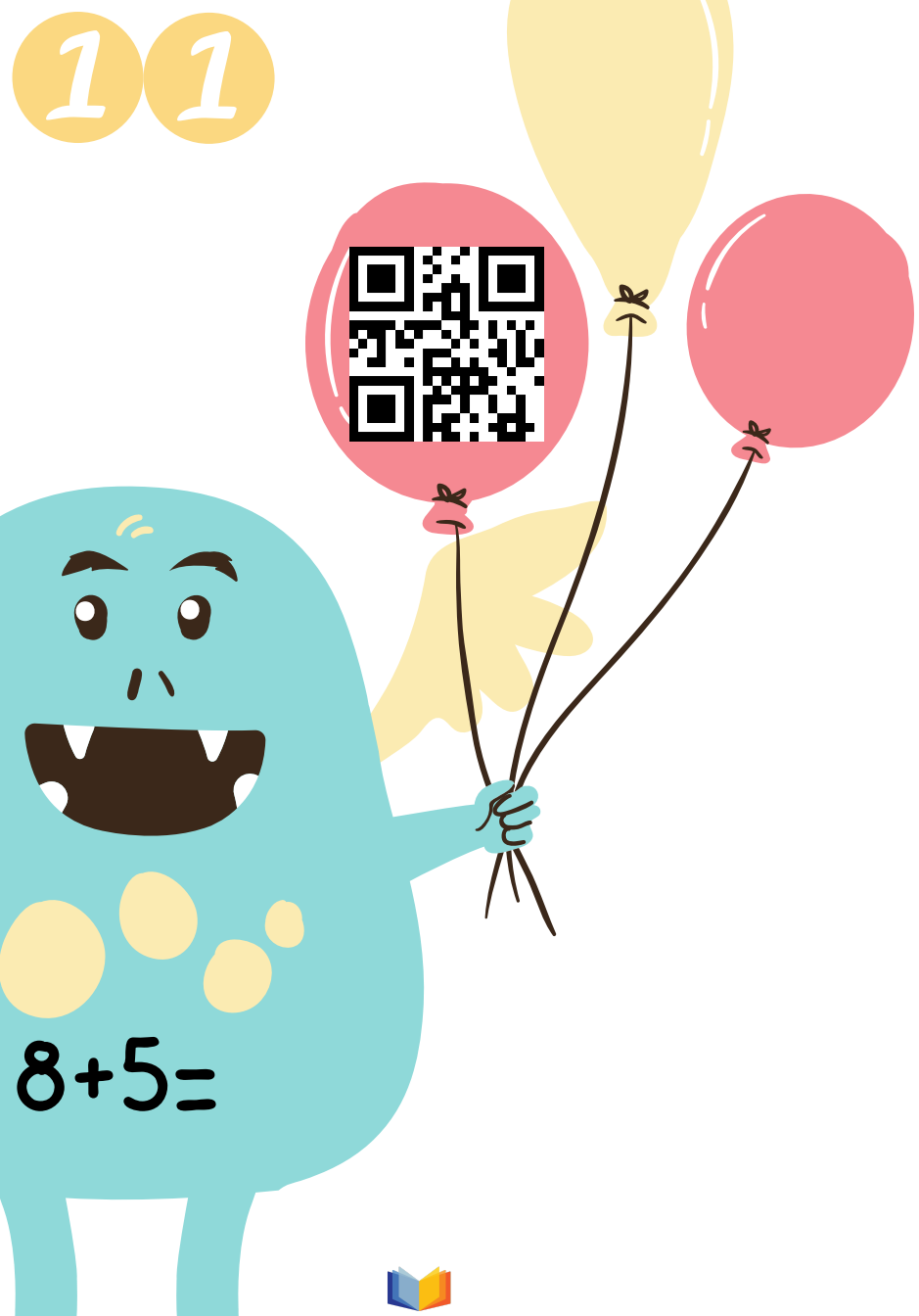

8+5=

12

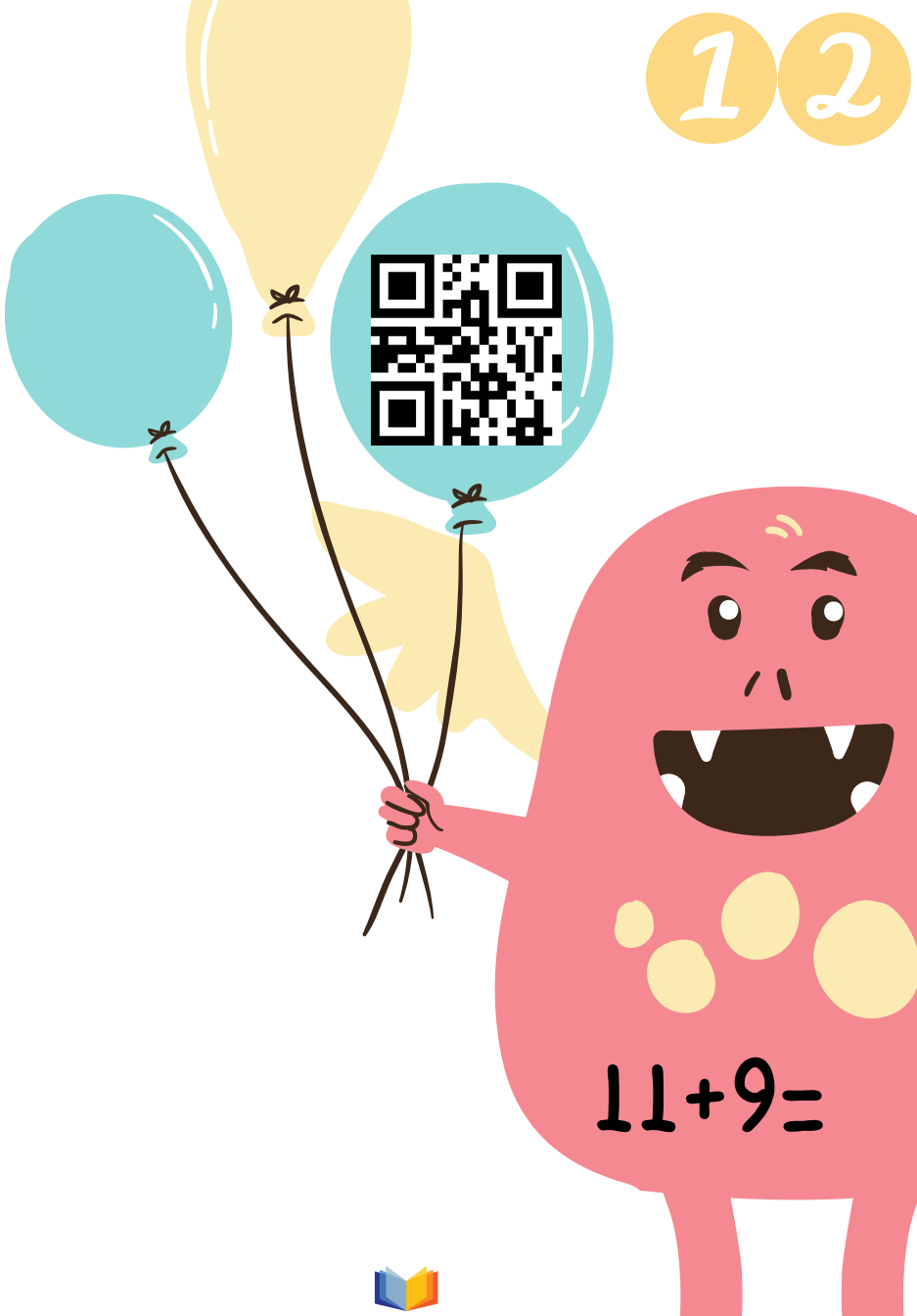

11+9=

Svarblað

Skrifaðu svörin inn í reitina.

1 2 3 4

5 6 7 8

9 10 11 12

Svarblað

Skrifaðu svörin inn í reitina.

1 2 3 4

5 6 7 8

9 10 11 12